GRADE 11 ESSENTIAL
UNIT C – 3-D GEOMETRY
ASSIGNMENT – NETS

Name: _____

Date: _____

Caution: Figures are not to scale! As usual! Measuring with a ruler is pointless, use the measurements given.

1.

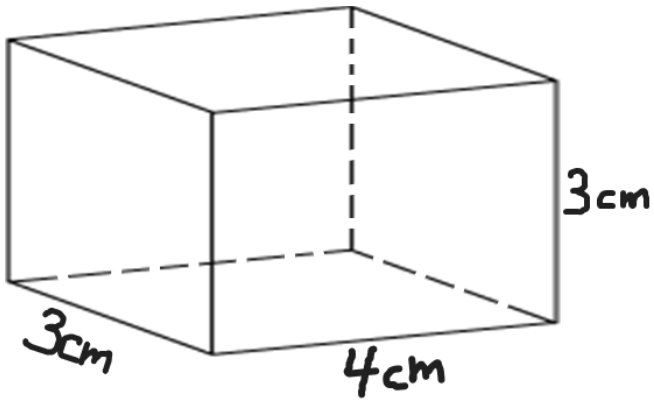

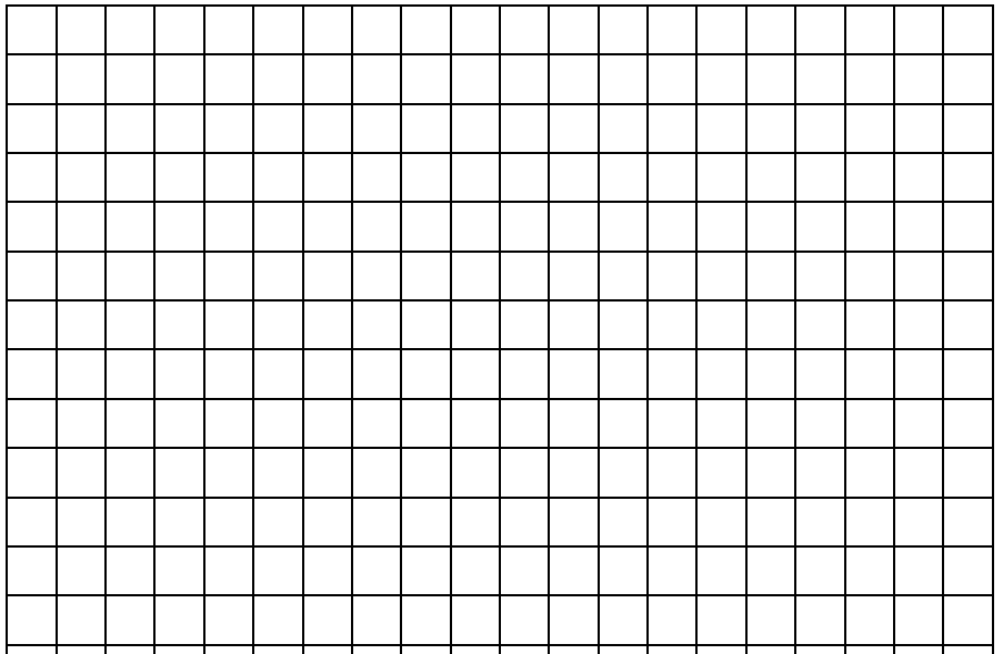

Accurately draw the net of this rectangular prism. (you may need to 're-scale' the grid, count by two's or nickels maybe)

2.

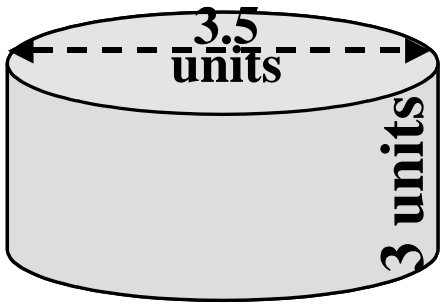

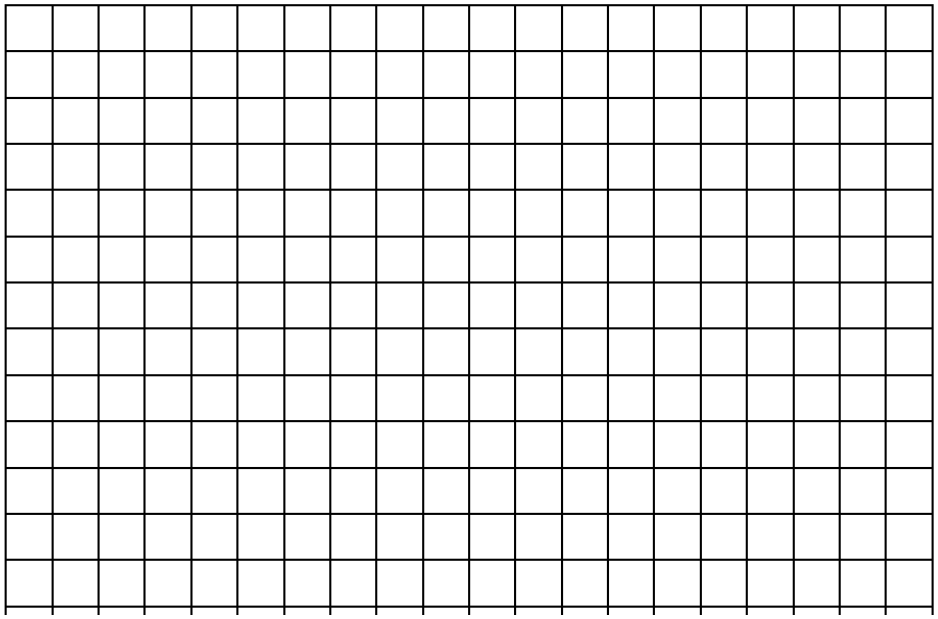

Accurately draw the net of this right cylinder. (you may need to 're-scale' the grid, count by two's or nickels maybe)

3.

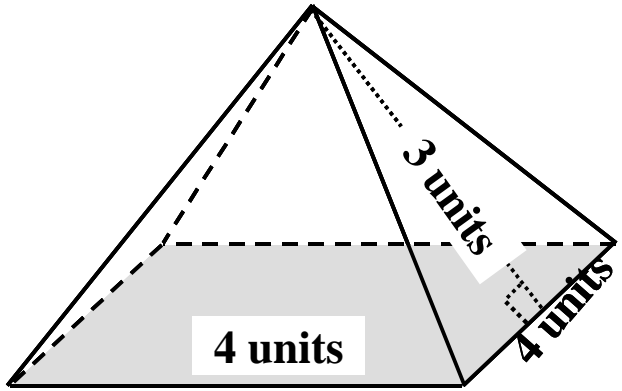

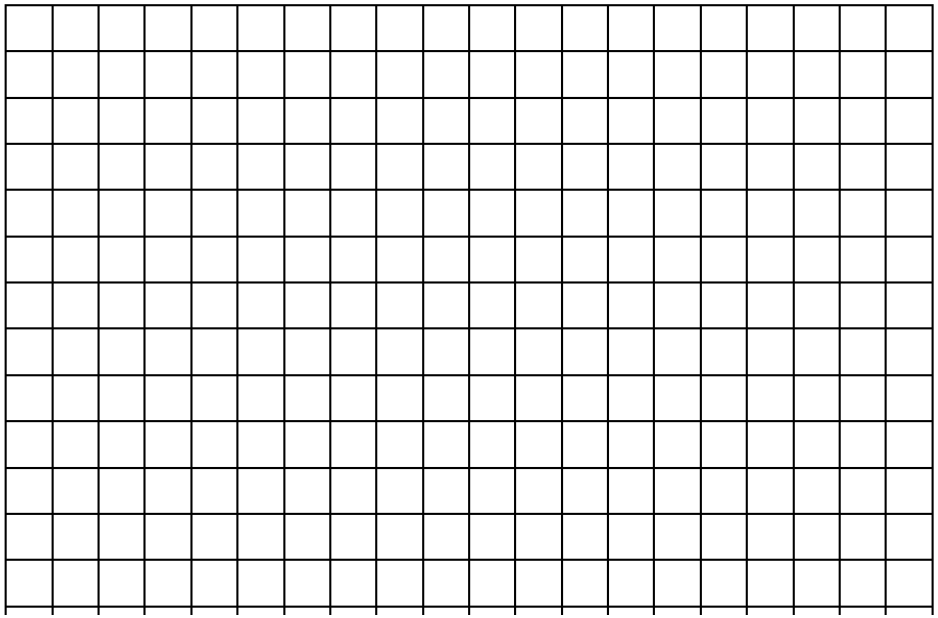

Accurately draw the net of this right square pyramid.

4.

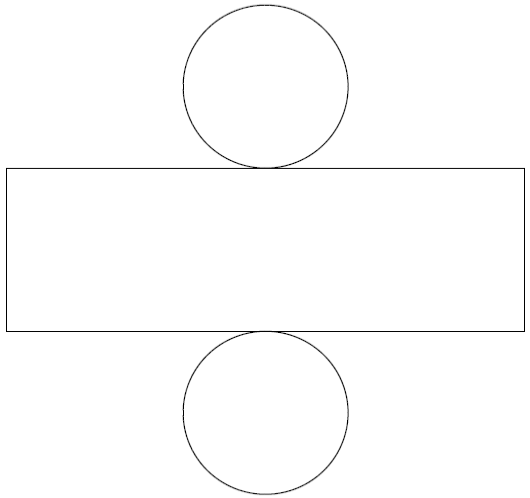

What type of three – dimensional figure would this net give?

5. Accurately draw the net of this right cylinder.

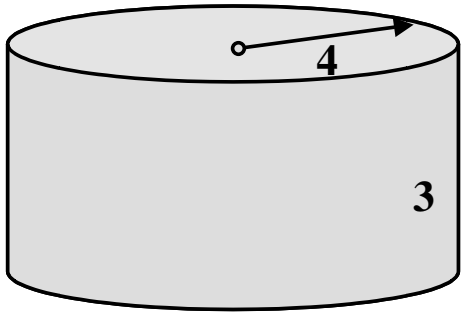

You will need to scale the grid, counting by 2's

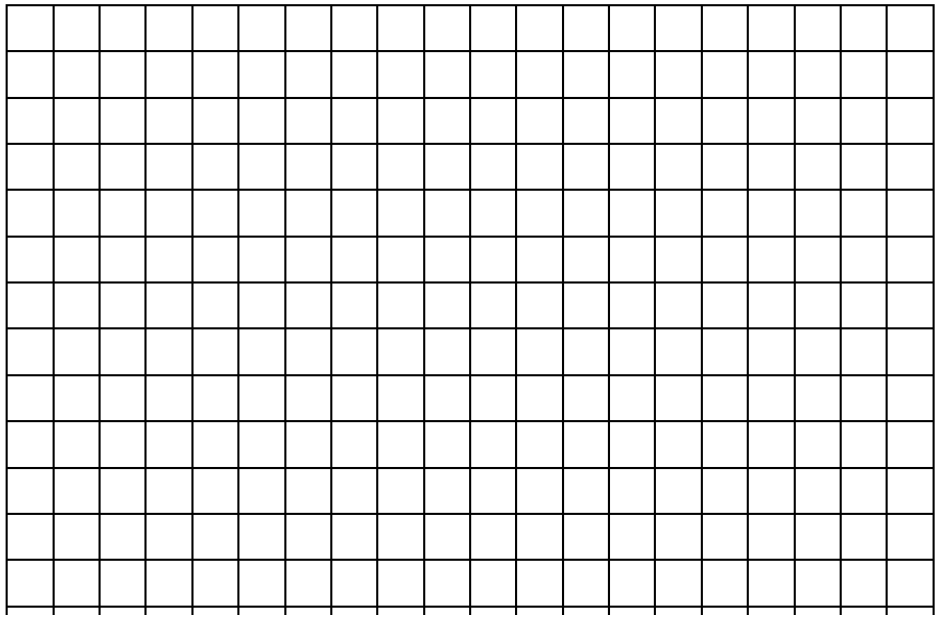

6.

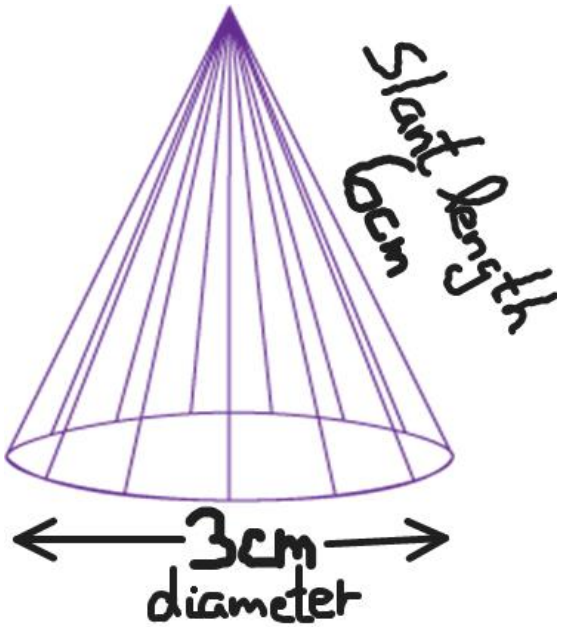

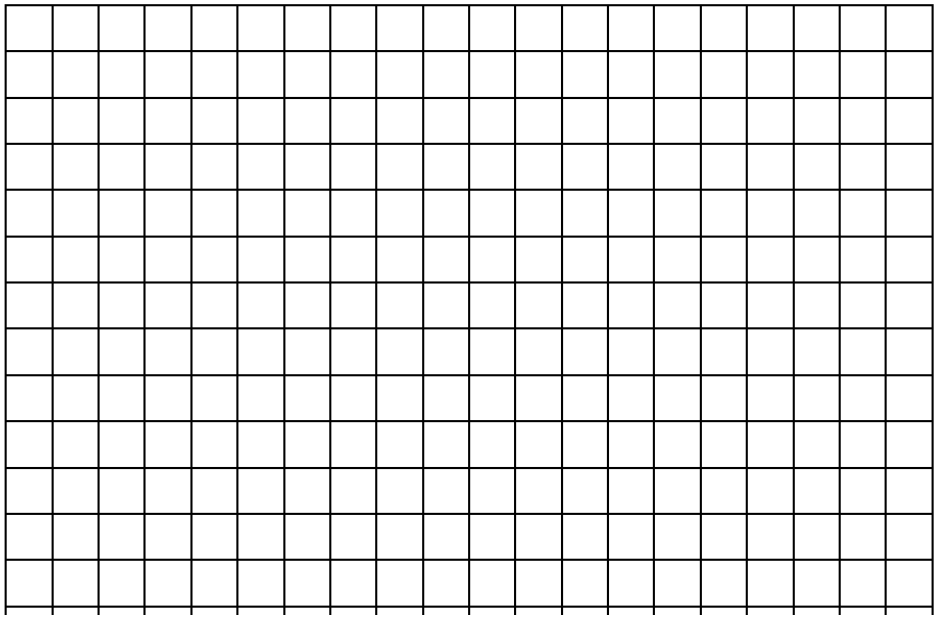

Accurately draw the net of this [right] cone (teepee).

Use the internet (your device) to figure this one out!

MrF

7.

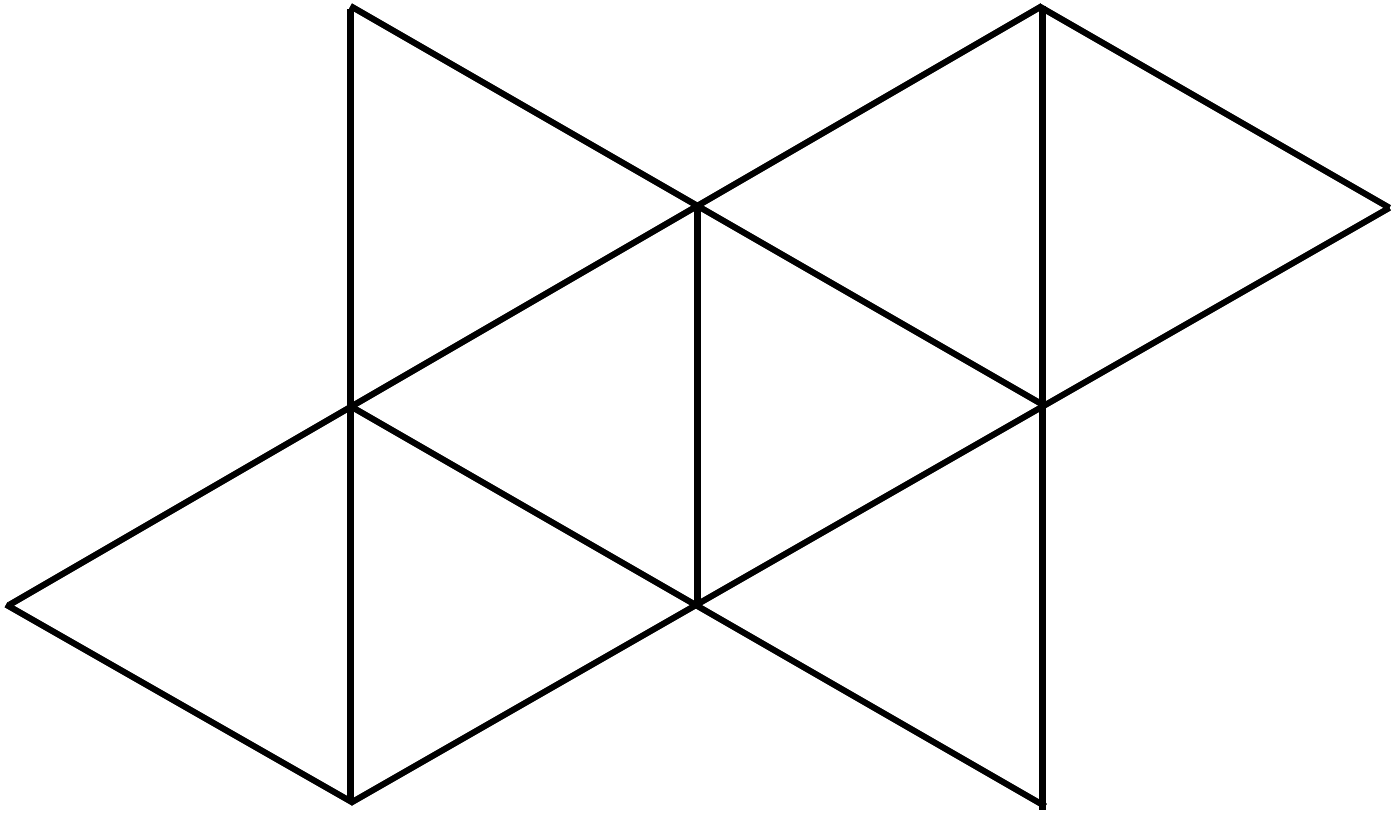

What three- dimensional shape does this make? Name it! Do some research. Better yet, cut it out and tape it up for an extra two marks!