**GRADE 11 ESSENTIAL**
**UNIT H – DESIGN**
**ISOMETRIC AND ORTHOGRAPHIC DRAWINGS**

MrF

**Name: _____**

**Date: _____**

**1. Draw this 3D object on Isometric Dot paper:**

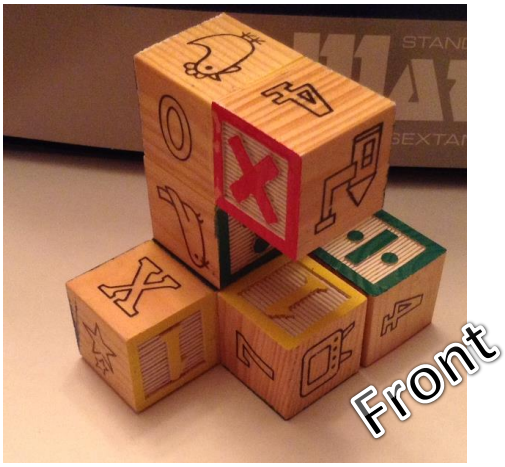


Isometric Dot Paper

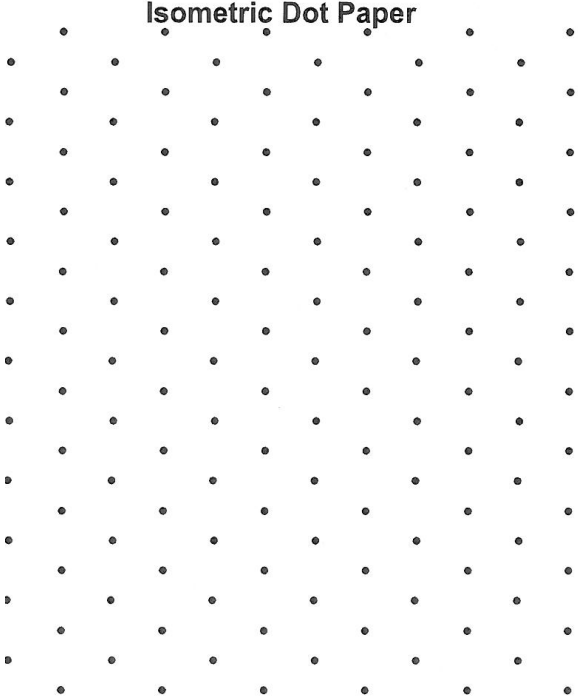

**2. Now draw it ↑ orthographically with a top (plan) , front, and side (right) view**

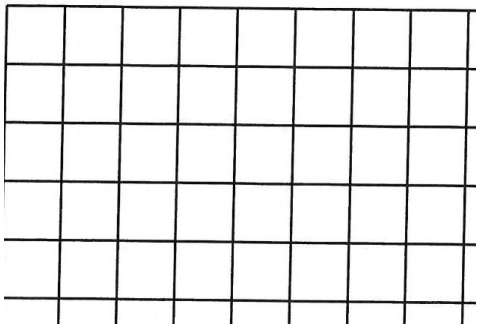

**Top (Plan)**

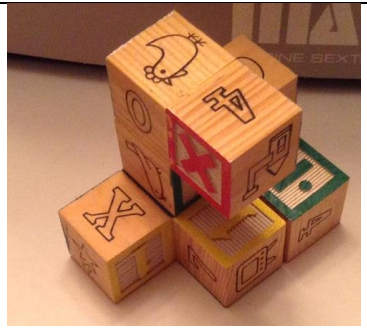

**Slightly higher view!**

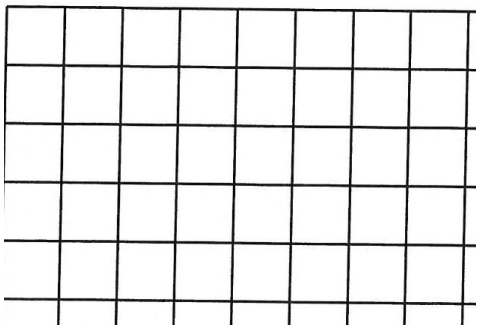

**Front**

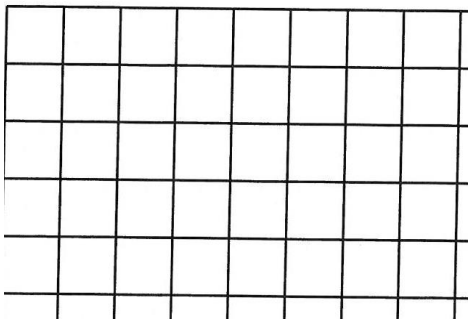

**Side**

**3. Draw this 3D object on Isometric Dot paper: (way difficult!?)**

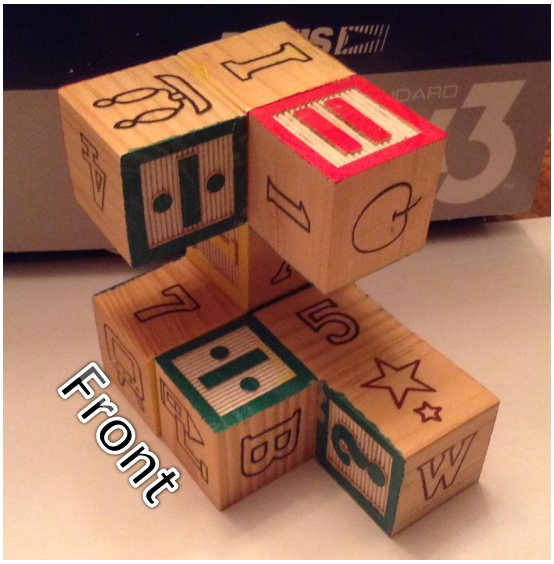


Isometric Dot Paper

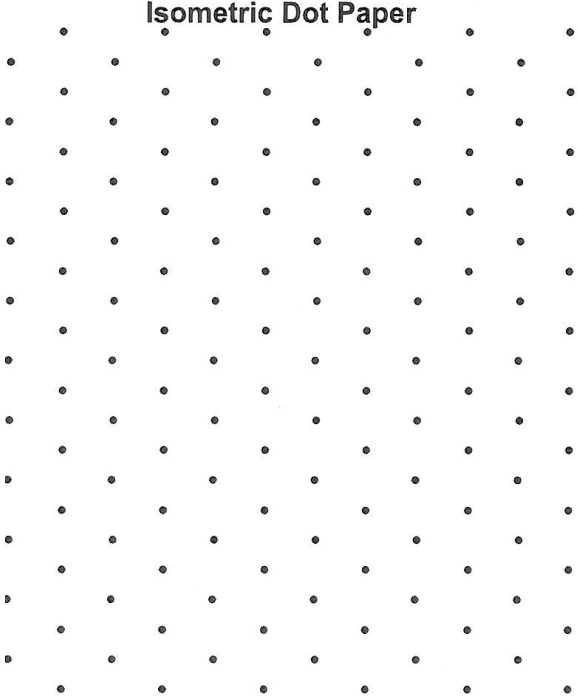

**4. Now draw it ↑ orthographically with a top (plan) , front, and side (right) view**

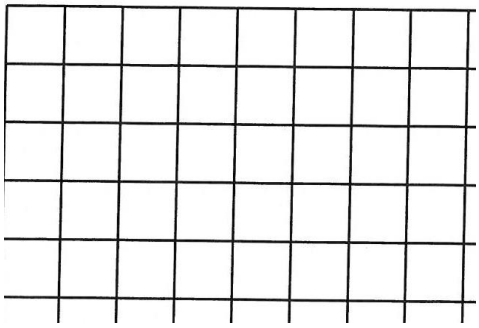

**Top (Plan)**

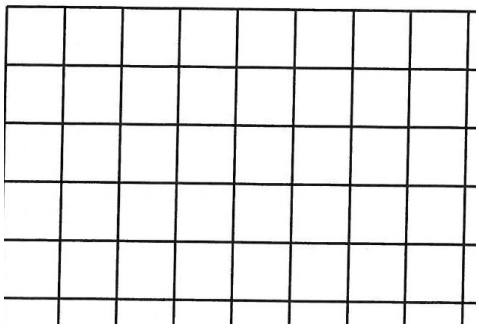

**Front**

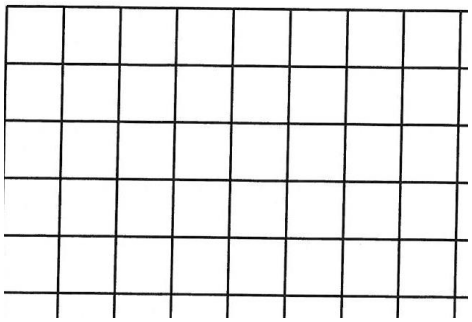

**Side**