WARMUP

1. Find the perimeter of each of the following polygons:

a)

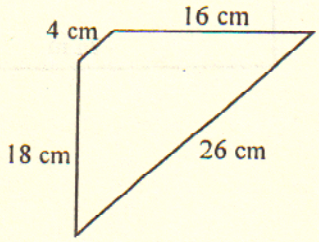

b)

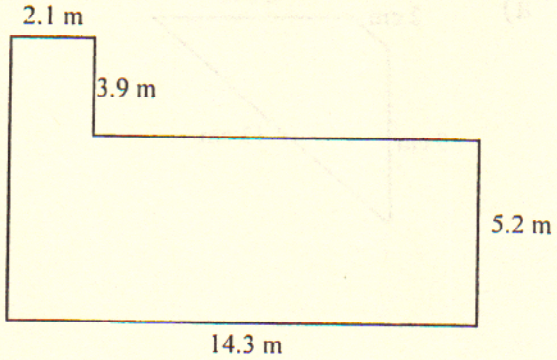

2. Find the perimeter and area for:

a)

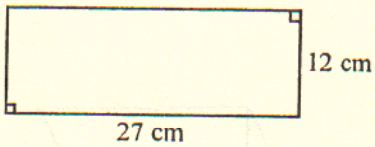

b)

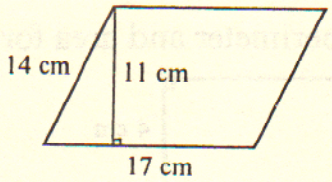

c)

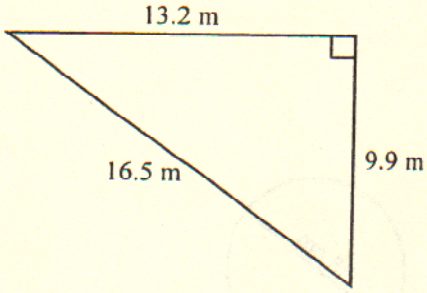

d)

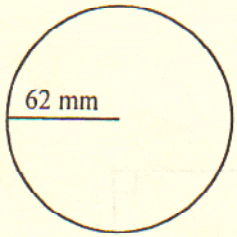